Revolving Angles

Follow the instructions below and remember that clockwise is this direction 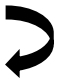 and counter-clockwise is the opposite direction.

Instructions	Starting Point	End Point (Answer)
¼ turn (90°) counter-clockwise	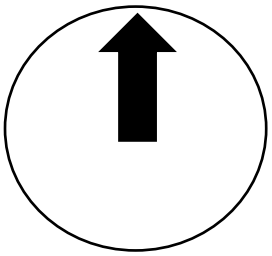	
½ turn (180°) clockwise	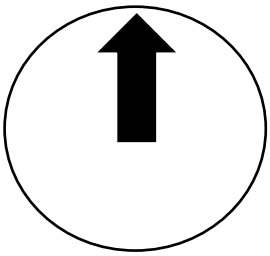	
Full turn (360°) counter-clockwise	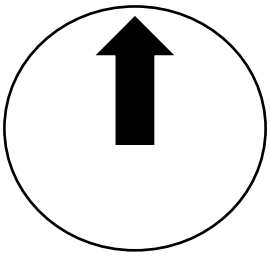	
¾ turn (270°) clockwise	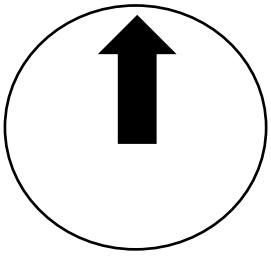	

3 half (1/2) turns counter-clockwise	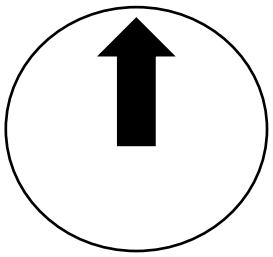	
One full turn and then three quarter turns clockwise	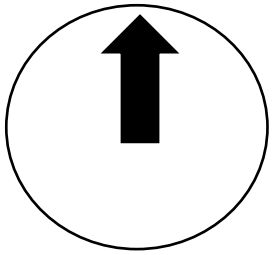	

<u>Please record all answers on sheet of paper and then take a picture of it and send it to</u> tirwin@nfsb.qc.ca.